ملحق (١)

١.إيصال خط مستقيم بين نقطتين.

١.

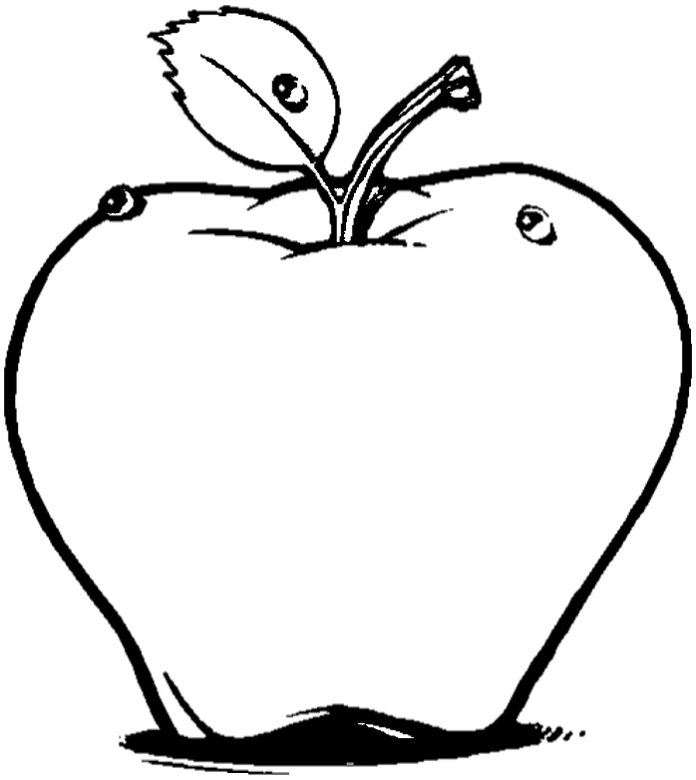

تلوين شكل.

٢. كتابة الاسم الشخصي للطالب، إضافة إلى كلمات يعرفها.

ملحق (٢)

رسم الأشكال الهندسية.

الملحق (٣)

١	٢
٣	٤
٥	٦

٧	٨
٩	١٠

ملحق (٤)

١. نسخ الأرقام من (١ _١٠).

١	٢	٣	٤	٥

٦	٧	٨	٩	١٠

٢. إملاء الأرقام (٠ _١٠).

ملحق (٥)

١.ورقة عمل ملاءمة العدد للمعدود ضمن المجموعة (٠-٥)

٠	
١	
٢	
٣	
٤	
٥	

٢.ورقة عمل ملاءمة العدد للمعدود ضمن المجموعة (٥-١٠)

٦	●●●●● ●●●●●
٧	●●● ●●●
٨	●●●●● ●●●●
٩	●●●● ●●●
١٠	●●●● ●●●●

ملحق (٦)

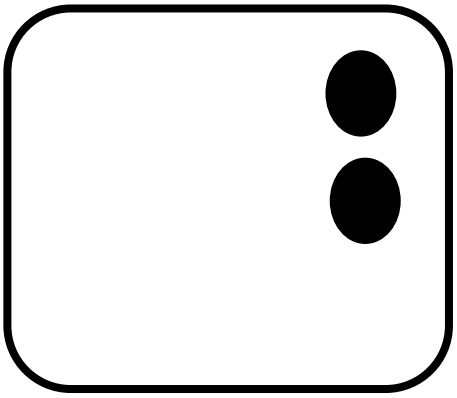

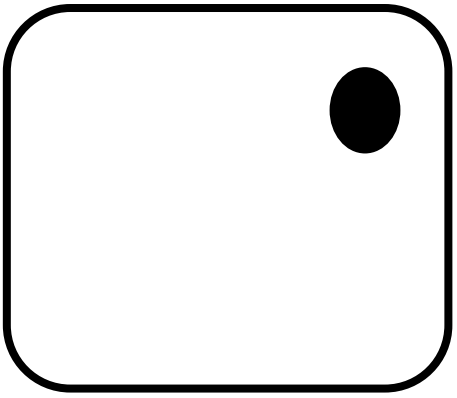

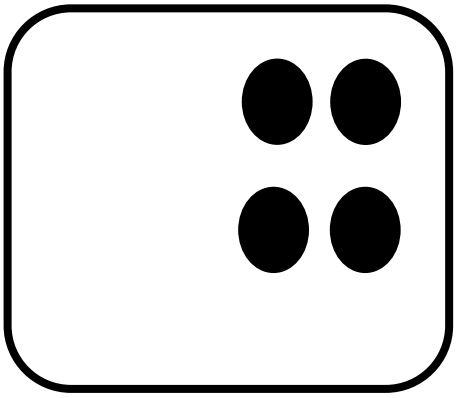

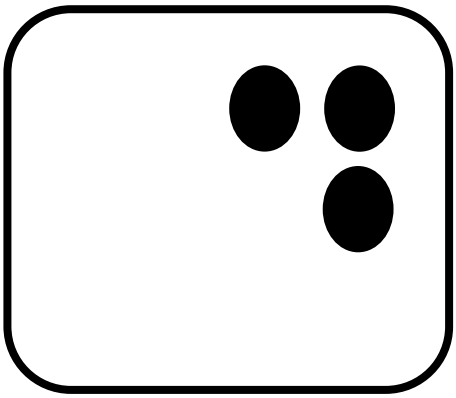

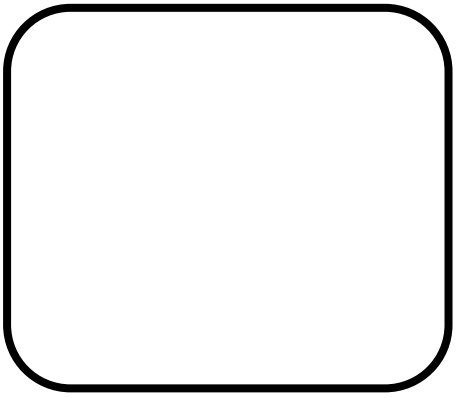

بطاقات תבניות לאי